חיבור

רשמו כמה דגים יש בסך הכל בכל תמונה

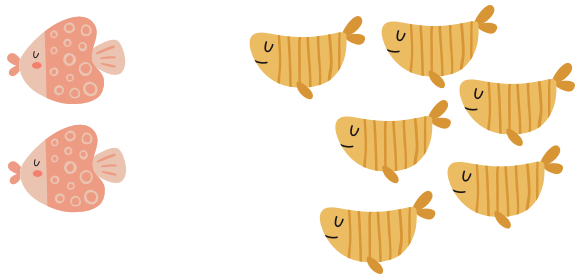

2 + 6 = _____

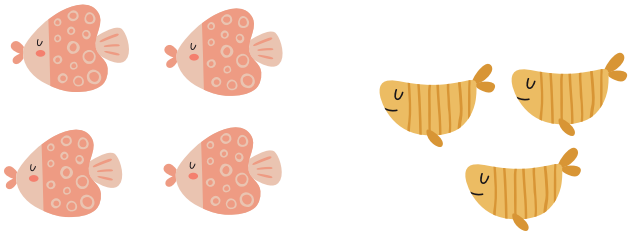

4 + 3 = _____

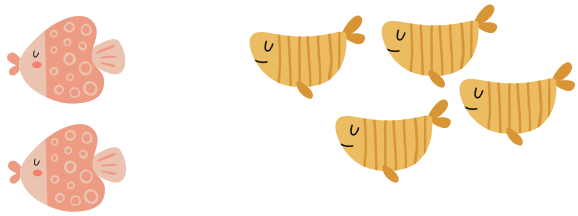

4 + 2 = _____

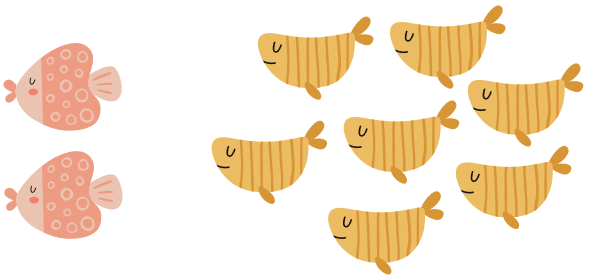

2 + 7 = _____

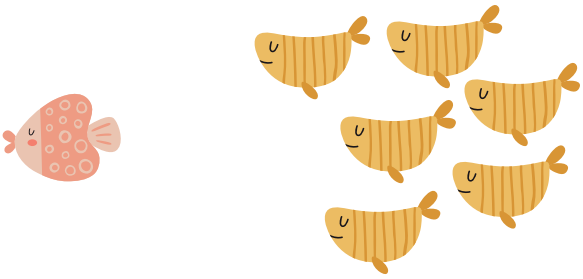

1 + 6 = _____

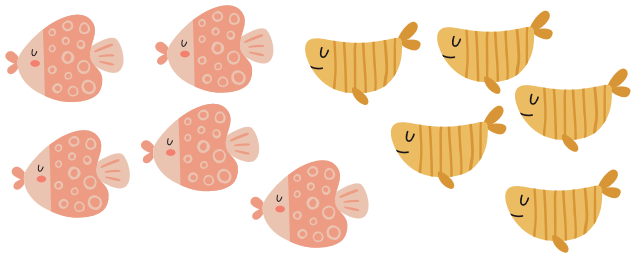

5 + 5 = _____

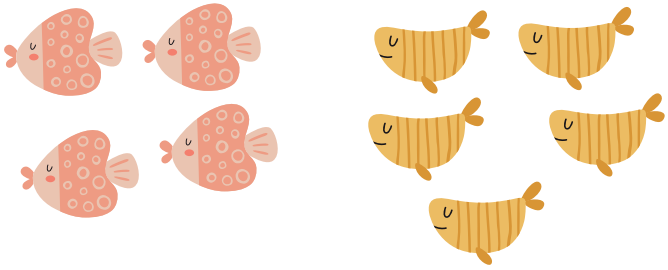

4 + 5 = _____

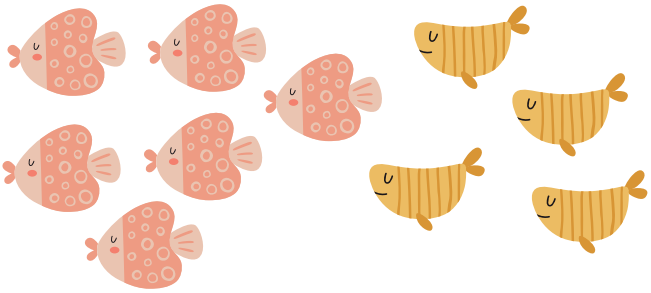

6 + 4 = _____

חוג אמאבא
חוסכים זמן ונהנים מזמן איכות